Carbon-Carbon Bond Formation

1. The carbonyl compounds, **F** and **G**, shown below, contribute to the flavour of coffee.

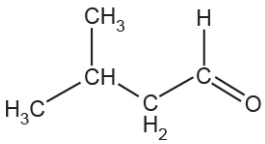

F

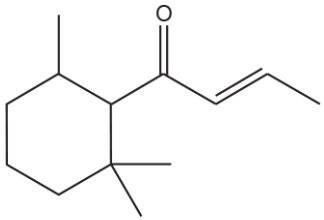

G

Compound **F** reacts with HCN using NaCN(aq) and H^+(aq).

i.

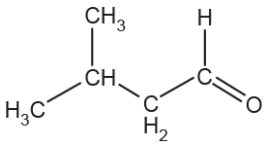

Outline the mechanism for the reaction of **F** with NaCN(aq) and H+(aq) and state the name of the mechanism. The structure of **F** has been provided.

Include relevant dipoles, lone pairs and the structure of the organic product.

Name of mechanism:

_____ **[5]**

ii. Explain why the mechanism in **(i)** involves heterolytic fission.

_____

_____

_____

_____ **[2]**

2.

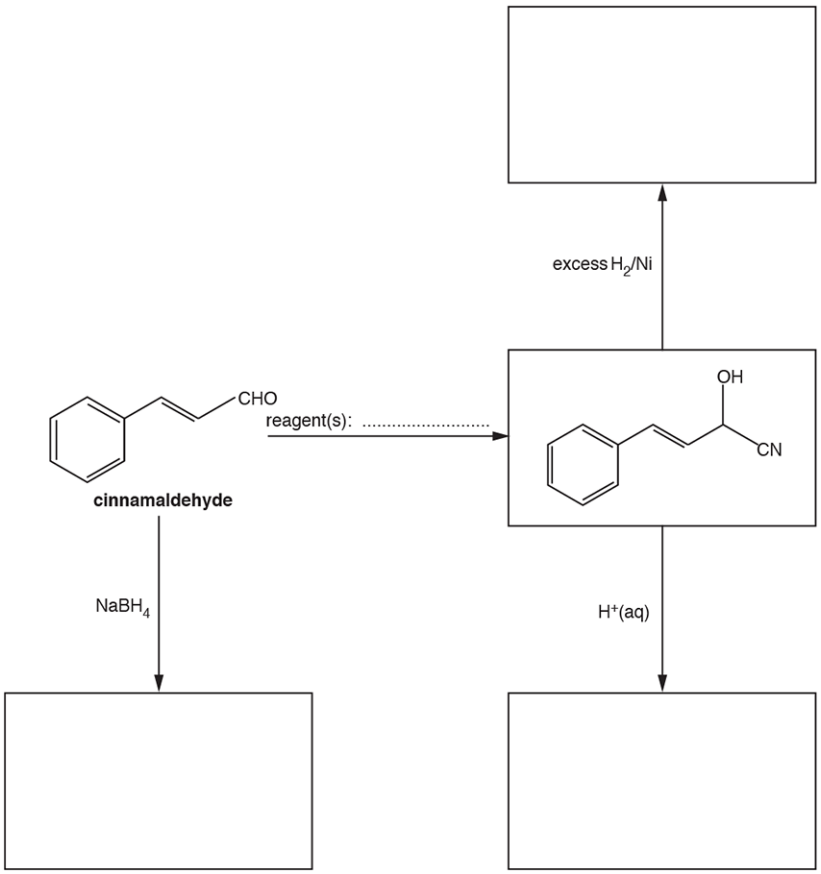

The flowchart below shows some reactions starting with cinnamaldehyde.

Draw the structures of the missing organic compounds in the boxes and add the missing reagent(s) on the dotted line.

[5]

3. This question is about organic compounds containing nitrogen.

Sodium cyanide, NaCN, can be reacted with many organic compounds to increase the length of a carbon chain.

i. 1-Chloropropane, $CH_3CH_2CH_2Cl$, reacts with ethanolic sodium cyanide by nucleophilic substitution.

Outline the mechanism for this reaction.

Include curly arrows, relevant dipoles and the structure of the organic product.

[3]

ii.

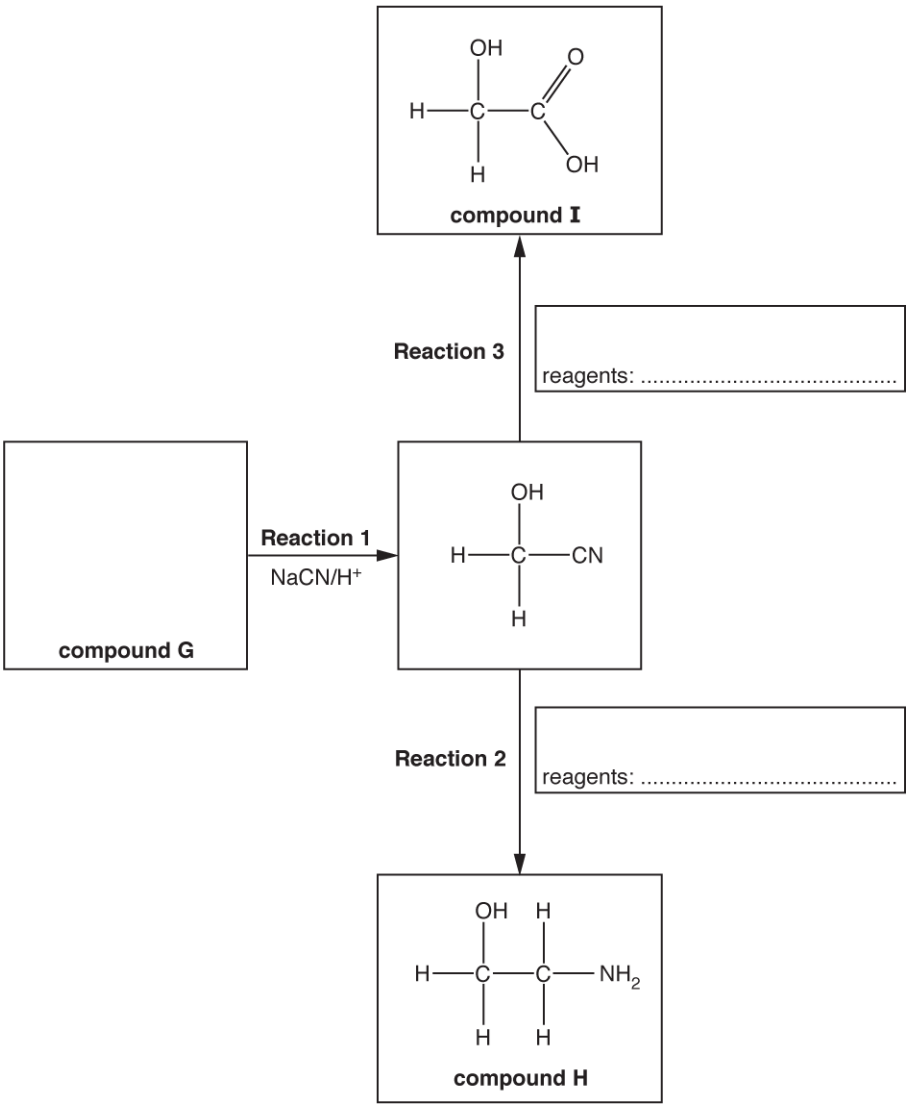

Compound **G** is used to synthesise compounds **H** and **I** as shown in the flowchart below.

Complete the flowchart showing the structure of compound **G** and the **formulae** of the reagents for **Reaction 2** and **Reaction 3**.

[3]

iii. Compound **H** reacts with dilute hydrochloric acid to form a salt.

Explain why compound **H** can react with dilute hydrochloric acid and suggest a structure for the salt formed.

Explanation

Structure

iv. Compound **I** is the monomer for the biodegradable polymer **J**.
Draw **two** repeat units of polymer **J** and suggest a reason why it is biodegradable.

---

[3]

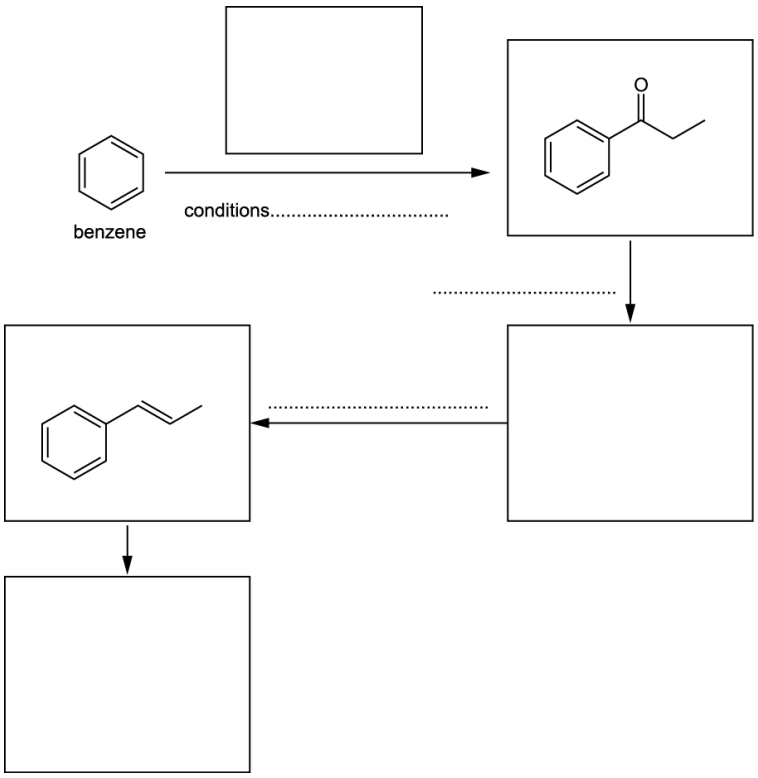

4(a). This question is about the synthesis of a polymer.

The flowchart below shows the synthesis of polymer **I** starting from benzene.

Draw the structures of the missing compounds in the boxes and add the missing reagents on the dotted lines.

repeat unit of polymer **I**

[6]

(b). Polymer **I** cannot be disposed of in landfill sites as it is not biodegradable.

Suggest **one** way of processing waste polymer **I** other than landfill and recycling.

---**[1]**

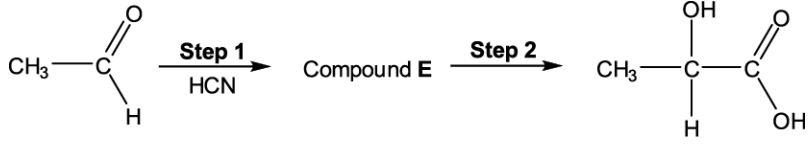

5(a). Lactic acid is a naturally occurring chemical, which can be synthesised from ethanal, CH_3CHO, as shown in the steps below.

lactic acid

i. Draw the structure for compound **E**.

[1]

ii. Suggest a reagent that could be used for **Step 2**.

[1]

iii.

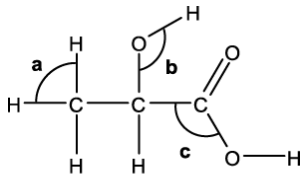

The displayed formula of lactic acid is shown below.

lactic acid

Suggest a value for each bond angle **a**–**c**.

Bond angle **a**: .....

Bond angle **b**: .....

Bond angle **c**: .....

[2]

(b)

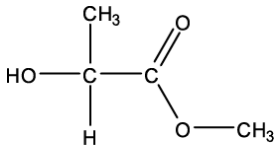

. Methyl lactate is an ester of lactic acid which is used as a solvent.

methyl lactate

Methyl lactate can be hydrolysed by refluxing with sodium hydroxide solution.

In this reaction the hydroxide ion acts as a nucleophile.

i. Suggest how the hydroxide ion can act as a nucleophile.

_____ **[1]**

ii.

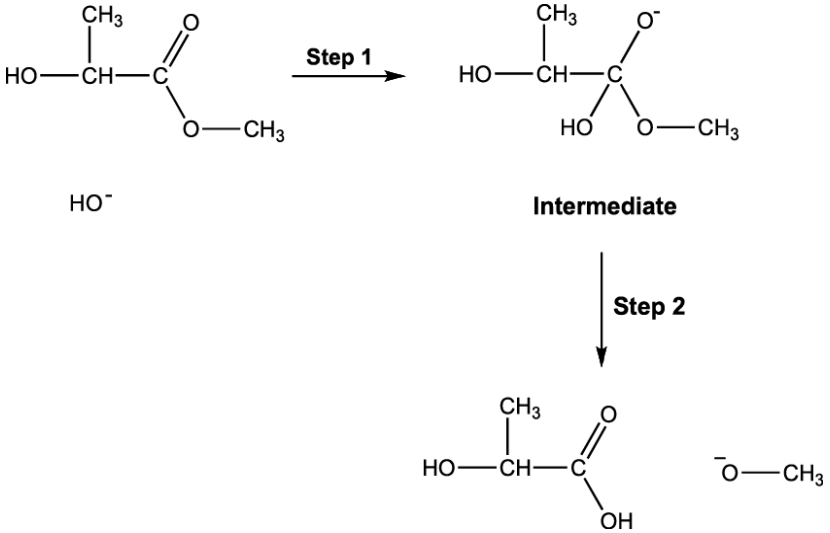

Part of the mechanism for the hydrolysis is shown below.

- Add relevant dipoles and curly arrows to show how the intermediate is formed in **Step 1** of the mechanism.
- Add curly arrows to show how the carboxylic acid and $^{-}OCH_3$ ion are formed from the intermediate in **Step 2** of the mechanism.

[4]

iii. Methyl lactate can also react with ethanoyl chloride.

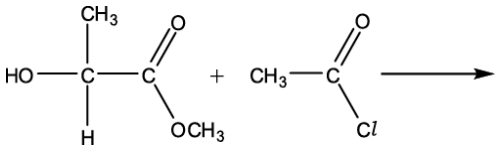

Complete the equation for this reaction.

[2]

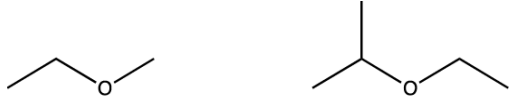

6(a). Ethers are a homologous series of organic compounds containing the R−O−R functional group.

The structures and names of two ethers are shown in **Fig. 4.1.**

methoxyethane **2-ethoxypropane**

Fig. 4.1

Draw the **skeletal** formula of the ether, 2-ethoxy-3-methylbutane.

[1]

(b). Ethers can be prepared by nucleophilic substitution of haloalkanes with alkoxide ions, RO^-.

i. Alkoxide ions can be prepared by reacting sodium with an alcohol. A gas is also formed.

Write an equation for the formation of methoxide ions from sodium and an alcohol.

_____ **[1]**

ii. Methoxyethane, shown in **Fig. 4.1**, can be prepared by reacting bromoethane, CH_3CH_2Br, with methoxide ions, CH_3O^-.

Suggest the mechanism for the nucleophilic substitution of CH_3CH_2Br with CH_3O^-.

Show curly arrows, charges, relevant dipoles, and products.

[3]

iii. In this mechanism, explain how CH_3O^- ions have acted as a nucleophile.

State the type of bond fission that takes place.

_____

_____

_____ **[1]**

(c). 2-Ethoxypropane, shown in **Fig. 4.1**, is analysed by ^{1}H NMR spectroscopy.

Complete the table to predict the ^{1}H NMR spectrum of 2-ethoxypropane.
You may **not** need to use all the rows.

Chemical shift, δ/ppm	Relative peak area	Splitting pattern

[4]

(d). In organic reactions, alkoxide ions can also act as a base.

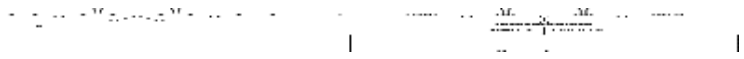

The diagram below shows an incomplete mechanism for the reaction of a diester with methoxide ions, CH_3O^- (**Step 1**), followed by reaction of the intermediate with bromoethane (**Step 2**).

i. For **Step 1**, add curly arrows to show how CH_3O^- reacts with the diester to form the intermediate.
In the box, draw the structure of the organic product formed in **Step 2**.

[3]

ii. Explain how CH_3O^- ions have acted as a base in this mechanism.

---

[1]

7. Molecules with more than one functional group are useful chemical 'building blocks'.

Compound **D**, $CH_3CH(OH)CH_2NH_2$, is an intermediate in the synthesis of a variety of drugs.

i. Compound **D** can be synthesised from ethanal, CH_3CHO.

Devise a **two-step** synthesis of compound **D** from ethanal.
- Give details of appropriate reagents and relevant conditions.
- Write an equation for each step, showing clearly all organic compounds.

---**[4]**

ii. Explain why compound **D** is very soluble in water.

Use a diagram in your answer.

---**[3]**

iii. Compound **D** reacts with propanedioic acid, $HOOCCH_2COOH$, to form a condensation polymer.

Draw a possible repeat unit of this condensation polymer.

Show clearly any functional group present in the repeat unit.

[2]

END OF QUESTION PAPER